STD - 4

Reg. No | | | | | | | | | | | |

Time: ***2 Hours***
Max. ***Marks: 100***

Name of the student: ..... *Div:* .....

Name of the school : .....

Instructions:

- *All questions are compulsory.*
- *Each objective question carries 2 marks each.*
- *Skill assessment questions carry 10 marks each.*
- *The total marks for the exam are 100.*
- *Choose the most appropriate answer from the given options and use the provided answer sheet for recording your answers.*

1. What is the value of 150 divided by 5?

a) 30 b) 25
c) 35 d) 40

2. In what type of water do mosquitoes commonly lay their eggs?

a) Fast-moving water
b) Stagnant water
c) Saltwater
d) Ocean water

3. Where is the headquarters of the United Nations located?

a) Paris, France b) Geneva,Switzerland
c) New York City, USA d) London, England

4. What is the opposite of 'Ancient'?

a) Old b) Modern
c) Past d) Historical

5. **Identify the sport from the given images where the player uses a racket to hit a shuttlecock over a net.**

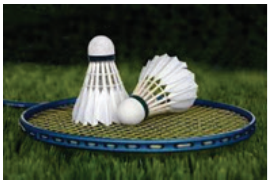
A

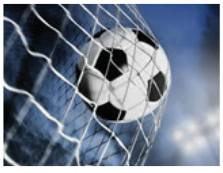
B

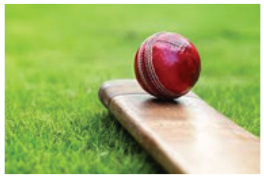
C

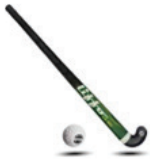
D

a) IMAGE A
b) IMAGE B
c) IMAGE C
d) IMAGE D

6. **Which device is primarily used for typing and sending emails?**

a) Keyboard
b) Monitor
c) Mouse
d) Printer

7. **Which is the tallest mountain in the world?**

a) K2
b) Mount Everest
c) Mount Fuji
d) Kilimanjaro

8. **Code of 'EL' is 'GN', then find the code of 'BD'.**

a) CE
b) BC
c) DE
d) DF

9. **Who painted the Mona Lisa?**

a) Vincent van Gogh
b) Leonardo da Vinci
c) Pablo Picasso
d) Claude Monet

10. **If two pencils cost ₹5, how much do five pencils cost?**

a) ₹10
b) ₹12.5
c) ₹25
d) ₹15

11. **Which ocean is known to be the coldest and is mostly covered with ice?**

a) Atlantic Ocean
b) Indian Ocean
c) Arctic Ocean
d) Pacific Ocean

12.

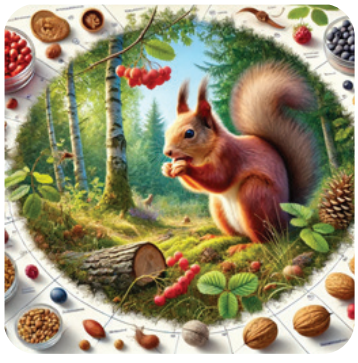

What is the primary food source of the animal shown in the image?

a) Nuts
b) Grass
c) Insects
d) Berries

13. What do we call the process of preparing the soil for planting seeds?

a) Harvesting
b) Sowing
c) Tilling
d) Watering

14. What is a baby horse called?

a) Puppy
b) Calf
c) Foal
d) Kid

15. If you rearrange the letters "CIFAIPC" you would have the name of a/an_____.

a) Animal
b) City
c) Ocean
d) Country

16. What is the next number in the sequence: 2, 4, 8, 16, ...

a) 24
b) 32
c) 48
d) 64

17. Which of the following is the smallest continent?

a) Antarctica
b) Australia
c) Africa
d) Europe

18. "He runs very fast." Identify the verb in this sentence.

a) He
b) runs
c) very
d) fast

19. What is 3/4 as a decimal?

a) 0.75
b) 0.25
c) 0.50
d) 0.95

20. What is the value of the question marks shown in the table?

Factors of ?	Factor Pairs of ?	Prime Factorisation of ?
1, 2, 3, 4, 6, 8, 9, 12, 18, 24, 36, and 72	1x72 2x36 3x24 4x18 6x12 8x9	2^3x3^2

a) 72 b) 81 c) 64 d) 56

21. Which of the following is a video conferencing tool?

a) Google Docs b) Zoom
c) Paint d) Spotify

22. What does IAS stand for?

a) Indian Administrative Service b) Indian Army Service
c) International Agricultural Society d) Indian Art Society

23. What is the main colour of the sunset?

a) Blue b) Orange
c) Black d) Pink

24. What is the result of multiplying 25 and 321?

a) 8025 b) 7025 c) 8625 d) 9125

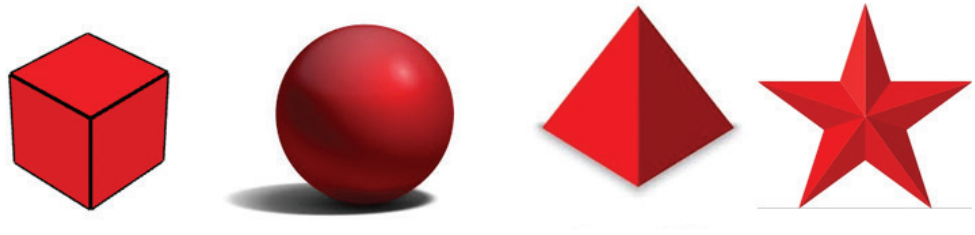

A. B. C. D

25. Look at the images above and identify the shape that can roll smoothly without tipping over.

a) Cube b) Sphere
c) Pyramid d) Star

26. During which phase of the Moon can you see a completely illuminated Moon?

a) New Moon b) First Quarter
c) Full Moon d) Third Quarter

27. Why vultures are called “nature’s clean-up crew”?

a) They eat fruits
b) They consume dead animals, reducing disease
c) They build homes
d) They protect other birds

28. Which animal is known for its ability to live both in water and on land?

a) Lion
b) Whale
c) Dolphin
d) Frog

29. Which of the following is the capital of France?

a) London
b) Paris
c) Rome
d) Berlin

30. Which gas is the most abundant in the Earth’s atmosphere?

a) Oxygen
b) Hydrogen
c) Carbon Dioxide
d) Nitrogen

31.

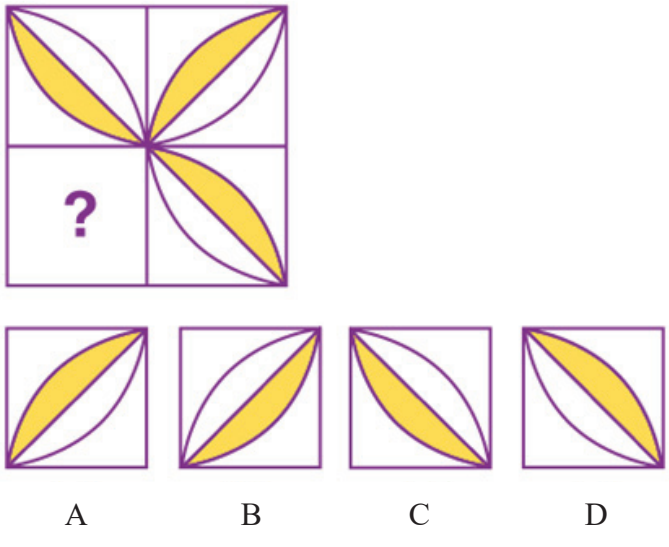

Which of the following options is suitable to complete the picture?

32. What is the hardest natural substance on Earth?

a) Gold
b) Iron
c) Diamond
d) Quartz

33. Which vitamin is known as the sunshine vitamin?

a) Vitamin A
b) Vitamin B
c) Vitamin C
d) Vitamin D

34. What is the chemical symbol for water?

a) H_2O b) O_2 c) CO_2 d) H_2

35. Which continent is known as the 'Dark Continent'?

a) Asia b) Africa
c) Europe d) Antarctica

36. Which organ purifies the blood in the human body?

a) Heart b) Liver
c) Kidney d) Lung

37. Which element is used in the making of computer chips?

a) Silicon b) Carbon
c) Iron d) Calcium

38. If 3 cats can catch 3 mice in 3 minutes, how long will it take 100 cats to catch 100 mice?

a)1 minute b) 3 minutes
c) 100 minutes d) 30 minutes

Read the poem and answer the questions that follow

There once was a frog who loved to sing,
He hopped on a log and made the trees ring.
His voice was so loud, it woke up the bees,
They buzzed all around, "Oh please, oh please!"
But the frog just laughed, "I'm the king of the pond!"
With a croak and a ribbit, he sang on and on!

39. What did the frog love to do?

a) Jump b) Sing
c) Swim d) Dance

40. Who did the frog wake up with his singing?

a) The birds b) The fish
c) The bees d) The turtles

Skill Assessment

I.

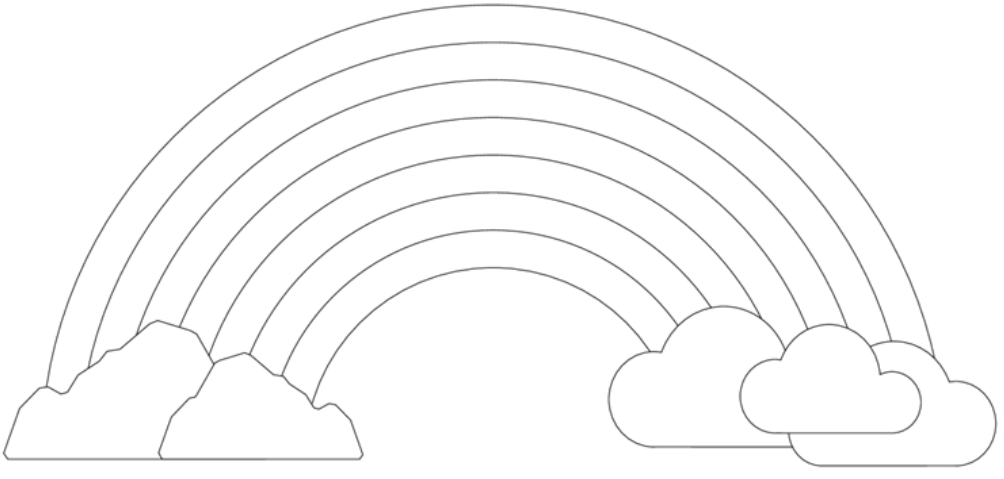

Colour the picture suitably considering the colours of a rainbow.

II.

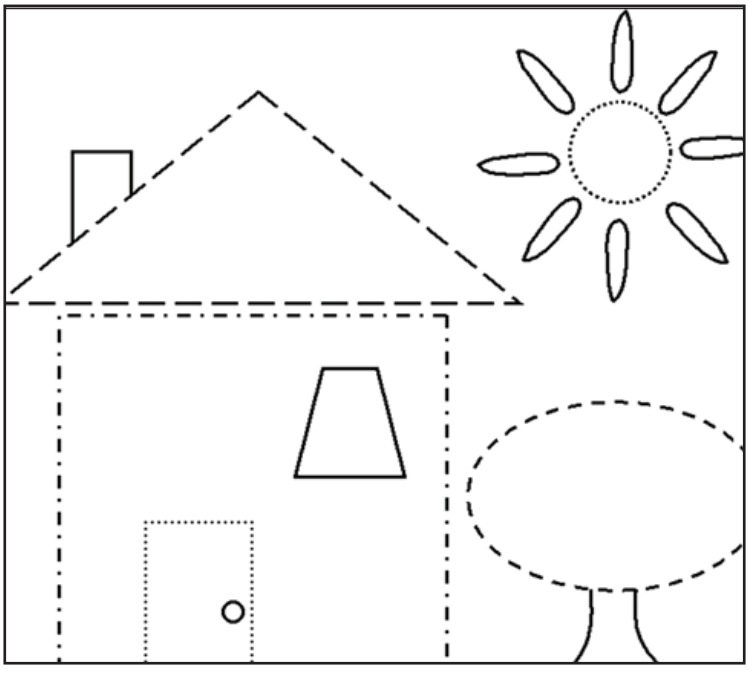

Complete the drawing and clour it as suggested below.

Trace the rectangle and colour them **brown.**
Trace the square and colour them **blue.**
Trace the triangle and colour them **red**
Trace the oval and colour them **green.**
Trace the circle and colour them **yellow**