# NTERNATIONAL SKILL ENHANCEMENT TRAINING (iSET) 2019

**CLASS 3**

- Max Marks 100
- All questions are compulsory.
- Each question carries 2 marks.

Name: _____ Reg No.: _____

1. A frog jumps 2 steps at a time. If he is on step 5, where will he reach after 2 jumps?

   a. __

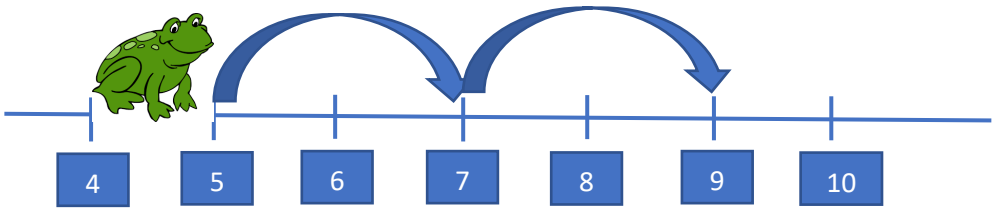


   b.

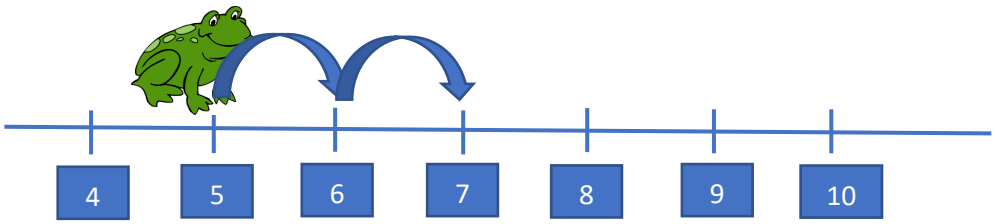


   c.

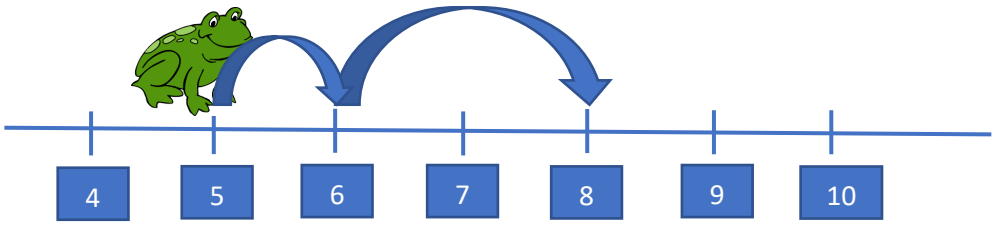


   d.

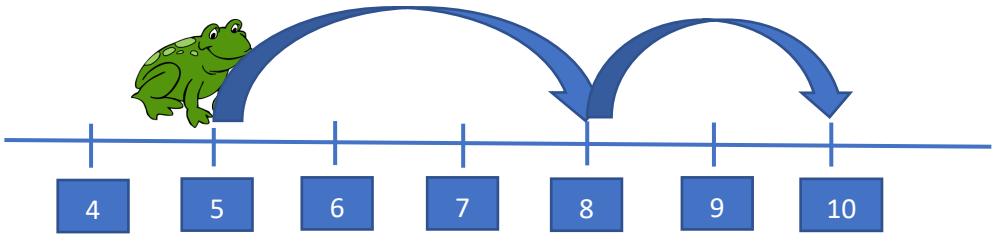

2. There are 684 pupils in a school. 297 of them are boys. How many girls are there in the school?
   a. 388
   b. 387
   c. 487
   d. 587

3. 12. Mrs Tanuja bakes 20 cup cakes. If she packs 4 cup cakes in one box, then how many boxes does she need to pack all the cakes?
   a. 7
   b. 6
   c. 5
   d. 3

4. Appu has 15 cats, 18 dogs and 13 rats. How many pets does Appu have altogether?
   a. 45
   b. 46
   c. 64
   d. 38

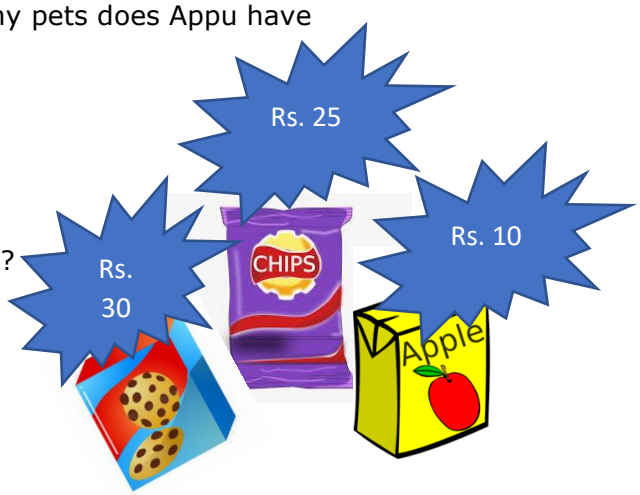


5. What is the total cost of the food items displayed?
   a. Rs. 75
   b. Rs. 85
   c. Rs. 65
   d. Rs. 70

6. Which of the following is not a bird?

| | | | |
|---|---|---|---|
| 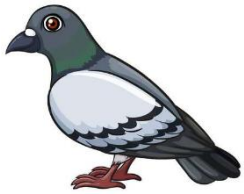 | 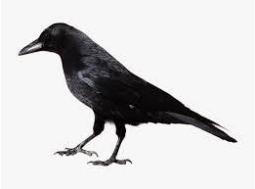 | 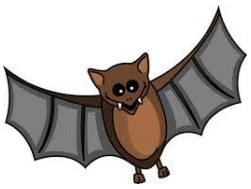 | 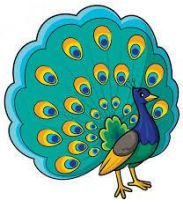 |
| a. | b. | c. | d. |

7. Which of the following parts of a computer runs the computer during power failure?

| | | | |
|---|---|---|---|
| 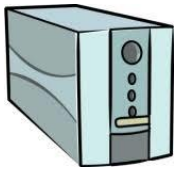 | 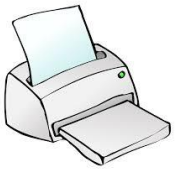 | 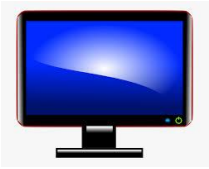 | 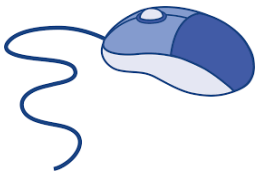 |
| a. | b. | c. | d. |

8. Which of the following modes of transport does NOT have an engine and is NOT pulled by animals?
   a. Bullock cart
   b. Cycle
   c. Jeep
   d. Car

9. We wear _____ clothes in summer to keep ourselves cool.
   a. Cotton
   b. Nylon
   c. Woollen
   d. Silk

10. Which of the following will not dissolve in water?
   a. Salt
   b. Sugar
   c. Sand
   d. Baking soda

11.

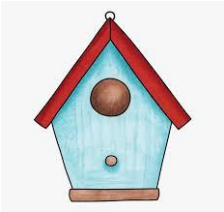

Komal built a birdhouse at summer camp. What shape is the piece of wood that was cut out to make the door of her birdhouse?

   a. Circle
   b. Triangle
   c. Square
   d. Rectangle

12. Third-grade students went to a theatre in 8 buses. Each bus took 30 students. How many students went to the theatre?
   a. 320
   b. 360
   c. 380
   d. 240

13. A class collected seven hundred fourteen box tops. Which number represents seven hundred fourteen?
   a. 704
   b. 714
   c. 740
   d. 741

14. Tanya started watching television at 8:00 p.m. She decided to go to bed 1 hour 40 minutes later. At what time did she go to bed?
   a. 10:30 p.m.
   b. 10:00 a.m.
   c. 9:30 p.m.
   d. 9:40 p.m.

15.

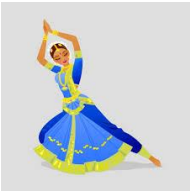

Choose the correct word for the picture.

   a. Writer
   b. Dancer
   c. Singer
   d. Painter

16. Choose the odd pair.
   a. Cat : Kitten
   b. Cow : Calf
   c. Parrot : Pigeon
   d. Dog : Puppy

17. Complete the sentence with the correct spelling of the word. The bear went over the _____.
   a. mountan
   b. mountain
   c. mountane
   d. montain

18.

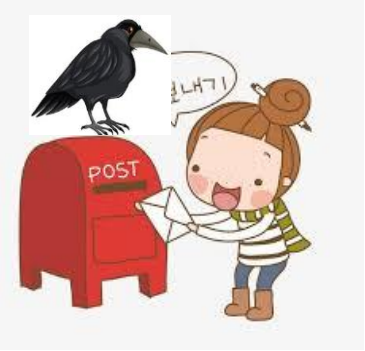

Choose the sentences to match the picture.

   a. The girl is posting a letter. A crow is looking at her.
   b. The girl is looking at the crow. The crow is posting a letter.
   c. The girl is buying vegetables. There is a post box.
   d. The girl is sitting. The crow is flying.

19. Meena made this pattern with balls:
   Which of the following uses a rule most similar to 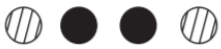 meena's pattern?
   a.
   b.
   c.
   d.

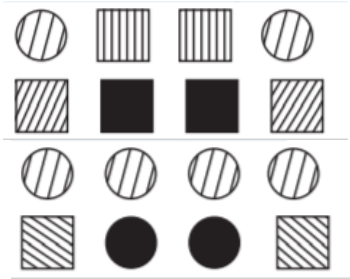

20. Where is Char Minar situated?
   a. Ahmedabad
   b. New Delhi
   c. Bangalore
   d. Hyderabad

21. Which is the national animal of India?
   a. Tiger
   b. Lion
   c. Elephant
   d. Deer

22. What comes next in this series:

| | | | | | | |
|---|---|---|---|---|---|---|
| **3** | **8** | **11** | | **14** | **17** | |

a. 19
b. 21
c. 20
d. 18

**For questions 23 to 25, fill in the blanks**

23. We get solar energy from _____.
    a. Wind
    b. Water
    c. Sun
    d. Coal

24. Capital of India is _____.
    a. Mumbai
    b. New Delhi
    c. Thiruvananthapuram
    d. Chennai

25. The present Chief minister of Kerala is _____
    a. Pinarayi Vijayan
    b. Oomen Chandy
    c. Ramesh Chennithala
    d. V S Achudanandan

**For questions 26 to 28, write whether true or false:**

26. All living thing need air to breathe. True
27. All birds can fly. False
28. Rice is an energy giving food. True.

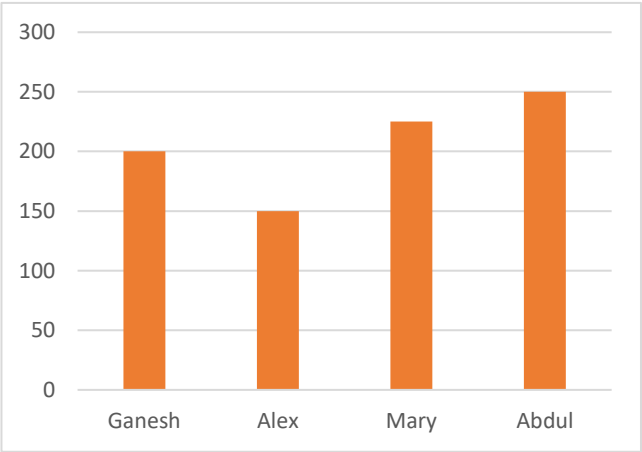

Answer the questions based on the graph showing the pocket money received in Rupees by four children.

29. Who receives the maximum amount of Pocket money?
    a. Ganesh
    b. Mary
    c. Abdul
    d. Alex

30. If Ganesh spends 150 Rupees from his pocket money how much will he be left with?
    a. Rs.100
    b. Rs.150
    c. Rs.50
    d. Rs. 200

31. How much money do Alex and Abdul have together?
    a. Rs. 400
    b. Rs. 250
    c. Rs. 300
    d. Rs. 500

Match the bird with the correct picture:

| | | |
|---|---|---|
| 32. | Vulture | 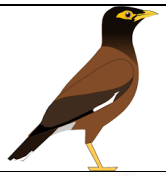 |
| 33. | Woodpecker | 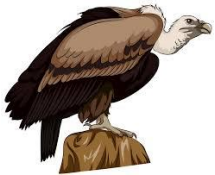 |
| 34. | Pigeon | 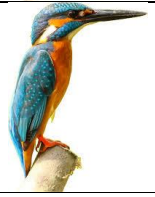 |
| 35. | Kingfisher | 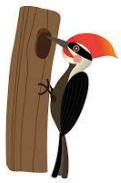 |
| 36. | Mynah | 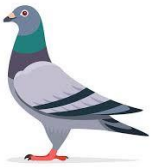 |

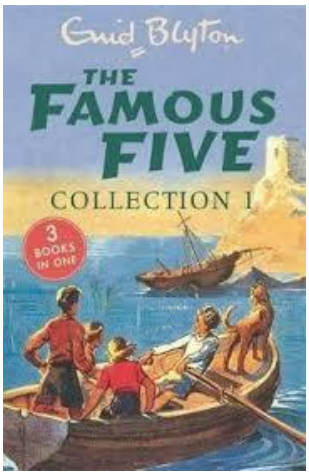

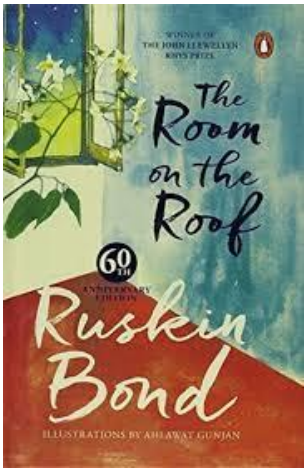

Look at the picture of books given here and answer the questions:

37. Who is the author of "The Famous Five"?
    a. Ruskin Bond
    b. Enid Blyton
    c. J K Rowling
    d. R K Narayan

38. Which book written by Ruskin Bond is given in the picture?
    a. The Blue Umbrella Cricket for the crocodile
    b. Rusty runs away
    c. The room on the roof

39. Which of the given options will complete the 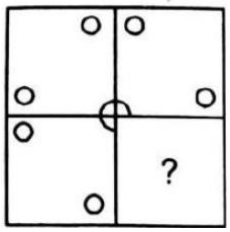 picture?

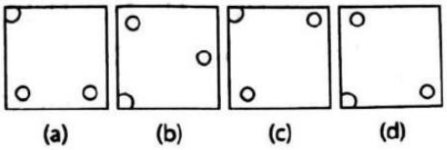


40. Which of the following options will complete the 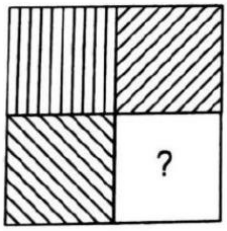 picture?

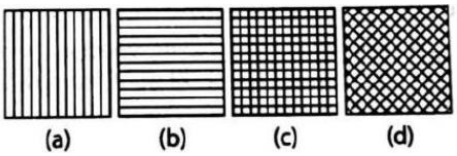


41. Which is the correct spelling?
    a. Binifit
    b. Benifit
    c. Benefit
    d. Binefit

**Read the passage given below and answer the questions**

Tom is going on a trip to the mountains.
Tom needs to take his bag. The bag is brown. The bag is small. The bag is small and brown.
Tom opens the bag. Tom wants to put things in the bag. Tom wants to pack his bag.

Tom puts a toothbrush in the bag.
Tom puts a map in the bag.
Tom puts boots in the bag.
Tom puts a camera in the bag.
Tom puts a book in the bag.
Tom closes the bag. But the bag cannot close!
Tom takes the boots out of the bag. He puts them on his feet.
Snap! Snap! Now the bag can close.
Tom is ready to go!

42. Where is Tom going?
    a. He is going on a trip to the city.
    b. B. He is going on a trip to the beach.
    c. C. He is going on a trip to the mountains.
    d. He is going on a trip to his home town.

43. Tom has a bag. His bag is
    I. small
    II. brown
    III. old
        a. I only
        b. I and II only
        c. I, II, and III
        d. I and III only
44. What does Tom put in the bag?
    I. a map
    II. money
    III. a jacket
        a. I only
        b. I and II only
        c. I, II, and III
        d. I and III only

45. Tom does not put _____ in the bag.
    a. boots
    b. a camera
    c. a hat
    d. a book

46. If you pack a bag, this mean you
    a. take things out of it
    b. put things into it
    c. open and close it
    d. keep it in the cupboard

47. Using the things in the bag, Tom can _____ on the trip.
    a. go fishing
    b. take pictures
    c. make a tent
    d. build a house

48. What does Tom take out of the bag?
    a. boots
    b. a camera
    c. a toothbrush
    d. a book

**Answer the questions 49 and 50 based on the following situation:**

Sana's father gave her a magnet for her birthday. When she took the magnet near some objects they stuck to her magnet, while some other objects did not stick to the magnet.

49. Which object would not have stuck to the magnet?
    a. Coins
    b. Metal safety pins
    c. Iron nail
    d. Plastic cup

50. If Sana took the magnet near a bowl having 50 metal safety pins, how many of them will stick or try to stick to the magnet?
    a. 30
    b. 50
    c. 40
    d. 45